Name: _____

Starter quiz

Add 3 numbers together in different contexts

1 What is 3 + 3 + 1? Tick **1** correct answer

- [ ] 5
- [ ] 6
- [ ] 7
- [ ] 8

2

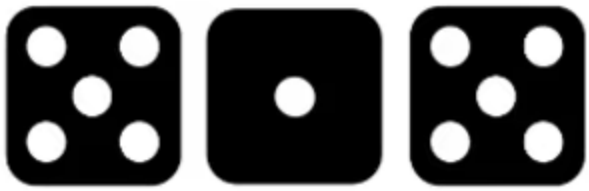

What is the sum of the three dice? Tick **1** correct answer

- [ ] 9
- [ ] 10
- [ ] 11
- [ ] 13

3 What is the missing number? Tick **1** correct answer

4 + 4 + ___ = 10

- [ ] 1
- [ ] 2
- [ ] 3
- [ ] 4

© Oak National Academy 2023. Produced in partnership with Mathematics in Education and Industry.
Licensed on the Open Government Licence v3.0, except where otherwise stated. See Oak terms & conditions.

4 What is the sum of 3 + 4 + 2? Tick **1** correct answer

- [ ] 6
- [ ] 7
- [ ] 8
- [ ] 9

5 Match the calculations to the correct sum. Write the correct letter in each box

a	4 + 4 + 3 =
b	6 + 6 + 1 =
c	5 + 5 + 2 =
d	4 + 5 + 5 =

	14
	11
	12
	13

6 The missing numbers both have the same value. What is that value? Tick **1** correct answer

___ + ___ + 4 = 16

- [ ] 5
- [ ] 6
- [ ] 7
- [ ] 8

© Oak National Academy 2023. Produced in partnership with Mathematics in Education and Industry.
Licensed on the Open Government Licence v3.0, except where otherwise stated. See Oak terms & conditions.