Name: _____

Starter quiz

Numbers can be added in any order

1

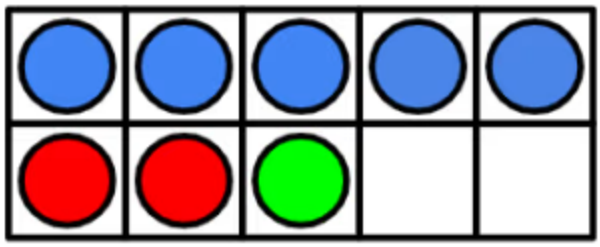

Which equation is represented by the tens frame? Tick **1** correct answer

- [ ] 4 + 3 + 1 = 8
- [ ] 4 + 2 + 2 = 8
- [ ] 5 + 3 = 8
- [ ] 5 + 2 + 1 = 8

2

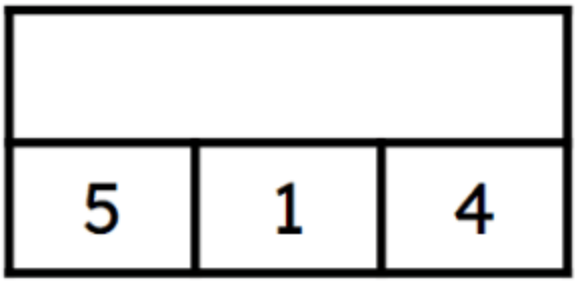

What is the sum of the numbers in the bar model? Tick **1** correct answer

- [ ] 8
- [ ] 9
- [ ] 10
- [ ] 11

© Oak National Academy 2023. Produced in partnership with Mathematics in Education and Industry.
Licensed on the Open Government Licence v3.0, except where otherwise stated. See Oak terms & conditions.

3

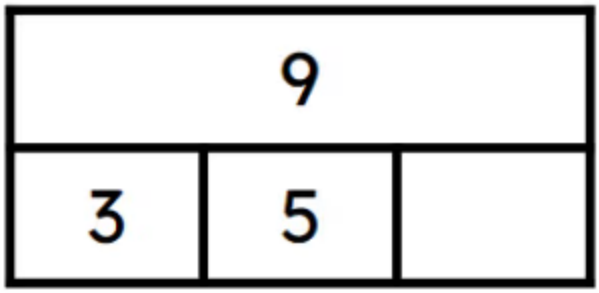

What addend is missing from the bar model? Fill in the blank

_____

4

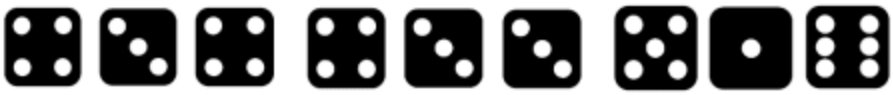

Which three dice have a sum of 11? Tick **1** correct answer

☐ ☐ ☐

5 What is the sum of 5 and 5 and 8? Fill in the blank

_____

© Oak National Academy 2023. Produced in partnership with Mathematics in Education and Industry.
Licensed on the Open Government Licence v3.0, except where otherwise stated. See Oak terms & conditions.

6

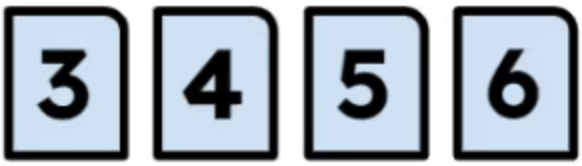

Alex chooses 3 of the number cards and adds them together. Which 3 cards did he choose if he gets a sum of 14? Tick **1** correct answer

- [ ] 4 and 5 and 6
- [ ] 3 and 5 and 6
- [ ] 3 and 4 and 6
- [ ] 3 and 4 and 5

© Oak National Academy 2023. Produced in partnership with Mathematics in Education and Industry. Licensed on the Open Government Licence v3.0, except where otherwise stated. See Oak terms & conditions.