Name: _____

Exit quiz

Add 3 numbers together in different contexts

1 What is the sum of 3 + 3 + 1? Tick **1** correct answer

- [ ] 5
- [ ] 6
- [ ] 7

2

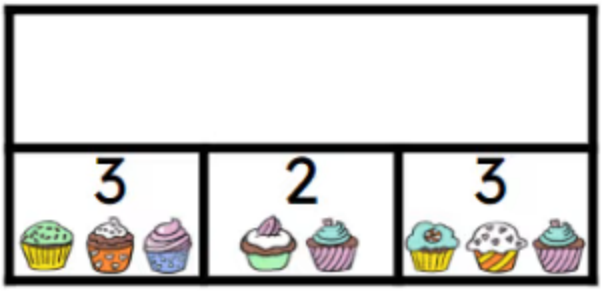

What is the sum of the numbers in the bar model? Tick **1** correct answer

- [ ] 6
- [ ] 7
- [ ] 8
- [ ] 9

3

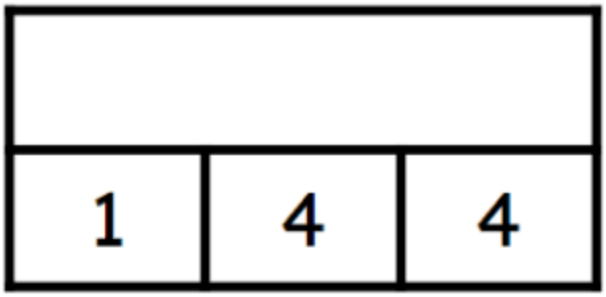

What is the sum of the numbers in the bar model? Tick **1** correct answer

- [ ] 8
- [ ] 9
- [ ] 10
- [ ] 11

© Oak National Academy 2023. Produced in partnership with Mathematics in Education and Industry. Licensed on the Open Government Licence v3.0, except where otherwise stated. See Oak terms & conditions.

4

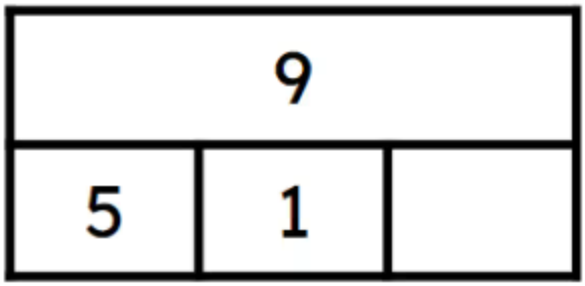

What is the missing addend? Tick **1** correct answer

- ☐ 2
- ☐ 3
- ☐ 4
- ☐ 5

5 What number is missing from this equation? Tick **1** correct answer

$$6 + 3 + \_\_\_ = 11$$

- ☐ 1
- ☐ 2
- ☐ 3
- ☐ 4

6

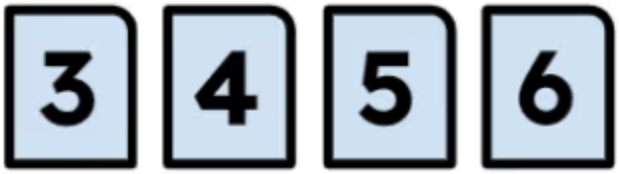

Alex chooses 3 of the number cards and adds them together. Which 3 cards did he choose if he gets a sum of 12? Tick **1** correct answer

- ☐ 6 and 5 and 4
- ☐ 6 and 5 and 3
- ☐ 6 and 4 and 3
- ☐ 5 and 4 and 3

© Oak National Academy 2023. Produced in partnership with Mathematics in Education and Industry. Licensed on the Open Government Licence v3.0, except where otherwise stated. See Oak terms & conditions.